BHAVANS SCHOLARSHIP-2020-21 CLASS IV

	QUESTION	OPTION_1	OPTION_2	OPTION_3	OPTION_4	ANSWER
1	Who is the author of 'Be Prepared'?	R K Narayan	Ruskin Bond	Swapna Dutta	Amitav Ghosh	OPTION_2
2	She told me _____ interesting story.	so	an	a	or	OPTION_2
3	He _____ done his homework.	have	are	was	has	OPTION_4
4	My sister loves books. This novel is for _____.	him	us	mine	her	OPTION_4
5	Find two words, one from each group, that are the closest in meaning. Group A: talkative, job, ecstatic Group B: angry, wind, loquacious	talkative and wind	job and angry	talkative and loquacious	ecstatic and angry	OPTION_3
6	Choose the correct word. You are _____ to come in.	aloud	alloud	allowed	alowed	OPTION_3
7	Fill in the blanks He is working hard _____ his exams begin tomorrow.	but	that	because	so	OPTION_3
8	2 hours = _____ seconds	180	720	7200	3600	OPTION_3

BVM ELAMAKKARA

9	Every point on a circle is at the same distance from the _____.	chord	centre	diameter	radius	OPTION_2
10	¾ of a KG = _____ grams	750 g	500g	250g	450g	OPTION_1
11	If the diameter of a circle is 14cm, then the length of its radius is	17 cm	28 cm	7 cm	4 cm	OPTION_3
12	The difference between the greatest and the smallest number formed by using the digits 5, 0, 3 and 2 is	3285	2835	8325	3852	OPTION_1
13	If 7246 is rounded off to the nearest hundreds, we get	7400	7000	7240	7200	OPTION_4
14	Which of the following has 2, 3 and 5 as factors?	6	10	15	30	OPTION_4
15	1000 ÷ 10 ÷ 10 = ?	1000	100	10	1	OPTION_3
16	The sum of z and y = 125. If y = 45, which equation can be used to find z?	z - y = 125	z + y = 45	z- 45 = 125	z + 45 = 125	OPTION_4
17	What is used as lead in pencils?	graphite	granite	marble	chalk	OPTION_1
18	The young one of a cockroach is known as	tadpole	nymph	caterpillar	fry	OPTION_2

BVM ELAMAKKARA

19	The sticky yellow coating formed on tooth due the attack of germs is _____	cementum	cavity	plaque	plague	OPTION_3
20	The type of adaptation by which animals change their body colour according to the colour of their surroundings is _____	camouflage	hebetation	aestivation	hebenon	OPTION_1
21	Which one, among the following is an oil seed?	potato	ground nut	coffee	tea	OPTION_2
22	In the presence of sunlight, green leaves change carbon dioxide and water into _____	chlorophyll	glucose	protein	stomata	OPTION_1
23	A cactus plant makes food in its _____	leaves	flowers	stem	roots	OPTION_3
24	Nutrients that give us energy are called _____	proteins	vitamins	minerals	carbohydrates	OPTION_4
25	A matter can change its state depending on _____	size	temperature	colour	shape	OPTION_2
26	Mangroves grow in _____	marshy areas	deserts	hills	sandy areas	OPTION_1
27	Which of the following is not a food crop?	sugar cane	wheat	millets	rice	OPTION_1
28	Where do the Western and Eastern Ghats meet?	Sahyadri Hills	Karakoram Hills	Purvachal Hills	Nilgiri Hills	OPTION_4

BVM ELAMAKKARA

29	Which mineral is known as 'Back Gold'?	Aluminium	Granite	Petroleum	Iron	OPTION_3
30	Choose from the options common snake found in the Thar Desert.	Viper	Indian Cobra	Sand Boa	Krait	OPTION_3
31	Which of the following is not a Union Territory	Ladakh	Chandigarh	Jammu & Kashmir	Sikkim	OPTION_4
32	In terms of area, India is the _____ largest country in the world.	second	fifth	seventh	eighth	OPTION_3
33	The boundary between India and Pakistan is called _____	Mac Mohan Line	Radcliffe Line	Palk Strait	Durand Line	OPTION_2
34	The Andaman Islands are separated from the Nicobar Islands by the _____	Bay of Bengal	Arabian Sea	Indian Ocean	Ten Degree Channel	OPTION_4
35	Which is India's highest sports award?	Rajiv Gandhi Khel Ratna	Arjuna Award	Dronacharya Award	Dhyan Chand award	OPTION_1
36	When is the International Yoga Day celebrated?	11 June	21 July	11 July	21 June	OPTION_4
37	Currency of Germany is _____	Euro	Ruble	Yen	Won	OPTION_1
38	The study of outer space is called _____	Astrology	Astronomy	Cosmonomy	Hydrology	OPTION_2

BVM ELAMAKKARA

39	Which bird is the international symbol of peace?	humming bird	dove	kiwi	mynah	OPTION_2
40	Who makes moves while being seated?	cricketer	chess player	the fisherman	badminton player	OPTION_2
41	The more you take out of it, the bigger it becomes. What is it?	a pit	soil	clay	turf	OPTION_1
42	If you rearrange the letters 'BARBIT' you would have the name of a / an_____	ocean	country	animal	fruit	OPTION_3
43	If you count from 1 to 100, how many 7's will you pass on the way?	20	10	19	11	OPTION_1
44	Look at the series 20, 15, 20, 17, 20, _____. Which number should come next?	20	19	21	22	OPTION_2
45	DNN, FPP, HRR, _____, LVV	HSS	HTT	JTT	JUU	OPTION_3
46	Which one of the five makes the best comparison? CAACCAC is to 3113313 as CACAACAC is to	31311313	33113311	31131133	31313113	OPTION_1
47	Find the odd one out. JUNE JULY MARCH AUGUST MAY	JULY	AUGUST	MARCH	JUNE	OPTION_4
48	Some letters are numbered, 1 2 3 4 and 5. Find the right combination of numbers so that when the letters are rearranged they form a meaningful word H F W T A	1 5 2 4 3	1 2 3 5 4	3 2 4 5 1	3 1 2 5 4	OPTION_4

BVM ELAMAKKARA

49	There are 4 more roosters than ducks on a farm. The total number of the legs of the roosters and ducks is equal to 44. How many roosters and ducks are there?	10 roosters and 6 ducks	9 roosters and 4 ducks	10 ducks and 6 roosters	none of these	OPTION_1
50	Melt : Liquid :: Freeze: ?	ice	solid	condense	gas	OPTION_2
51	The hollow leaves of this plant are filled with nectar. When insects come to drink this nectar, the lid closes and they are slowly digested by the plant. This plant is the	lotus	pitcher plant	venus flytrap	water hyacinth	OPTION_2
52	Which state is not among the Seven Sisters?	Tripura	Nagaland	Sikkim	Meghalay	OPTION_3
53	Which of the following have definite volume?	solids and gases	solid, liquid and gases	liquid only	solid and liquid	OPTION_4
54	Which type of soil is best for growing plants?	clayey	sandy	loam	alluvial	OPTION_3
55	Examples of precious stones are _____	diamond, topaz, garnet	ruby, garnet	ruby, emerald	all of the above	OPTION_3

BVM ELAMAKKARA